EJERCICIO DE SUMA

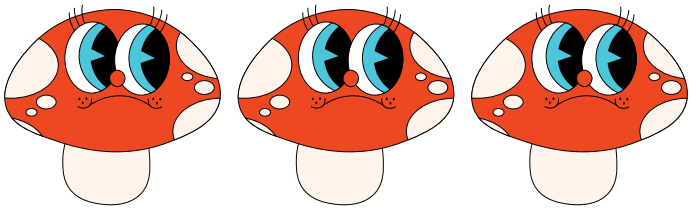

+ 1 =

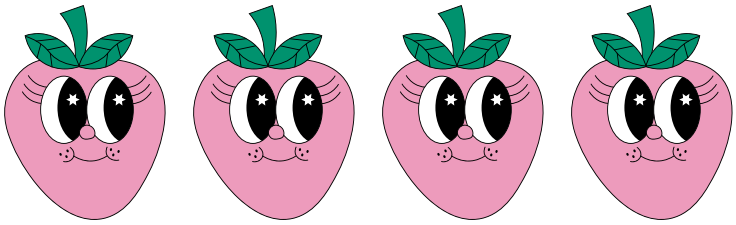

+ 5 =

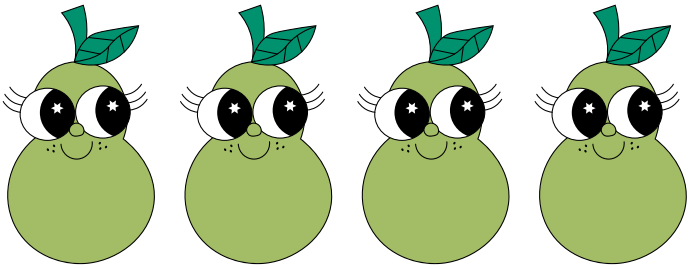

+ 3 =

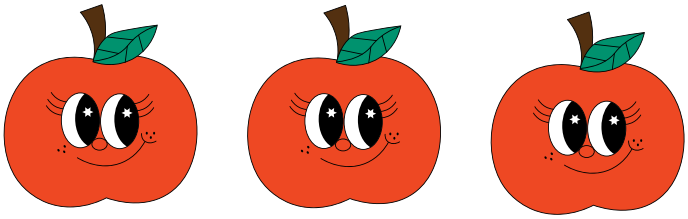

+ 2 =

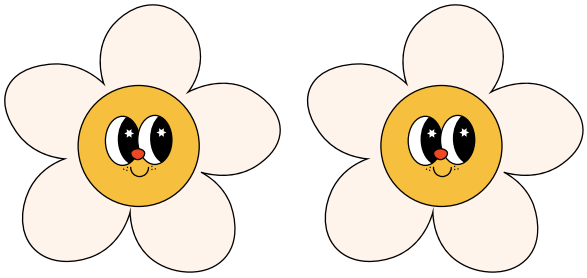

+ 4 =

Más recursos en:

www.webdelmaestro.com